Dividing shapes into four equal parts

Grade 1 Fractions Worksheet

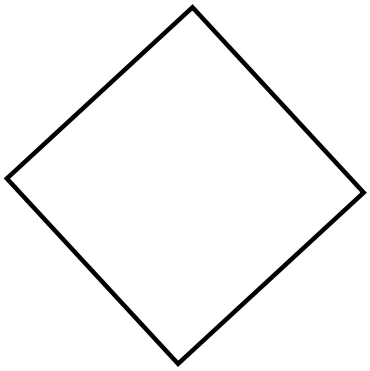

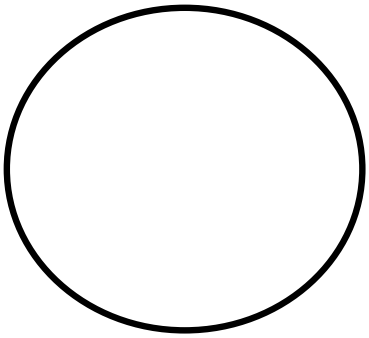

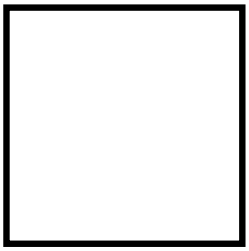

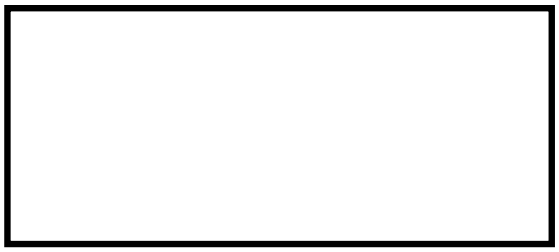

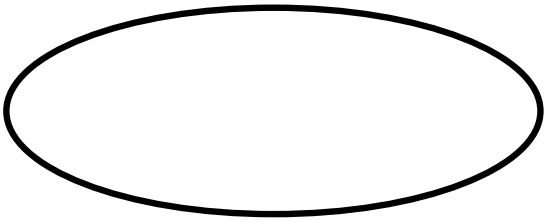

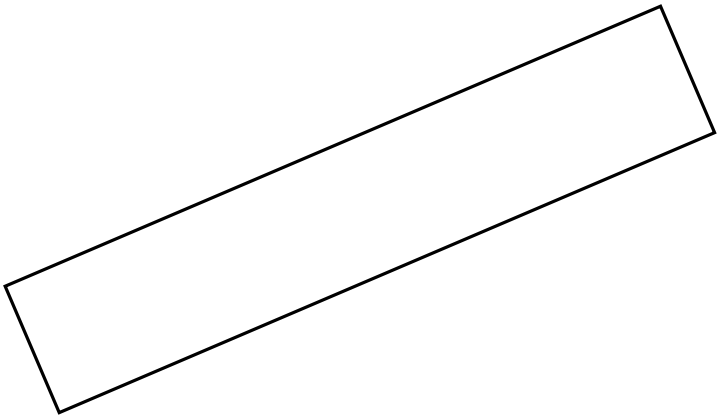

Draw lines to divide these shapes into 4 equal parts.

Dividing shapes into four equal parts

Grade 1 Fractions Worksheet

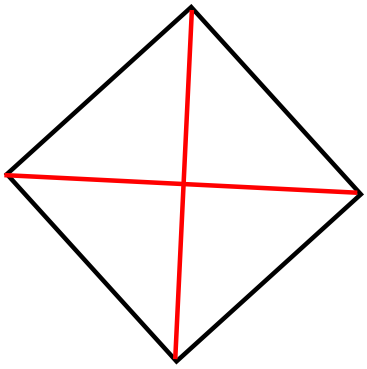

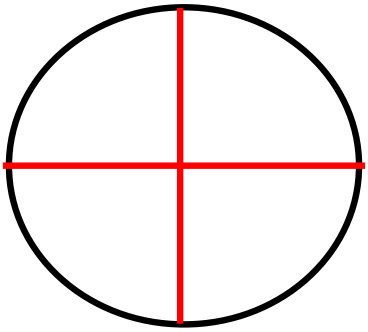

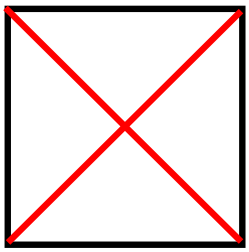

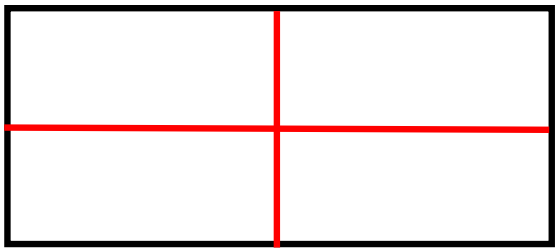

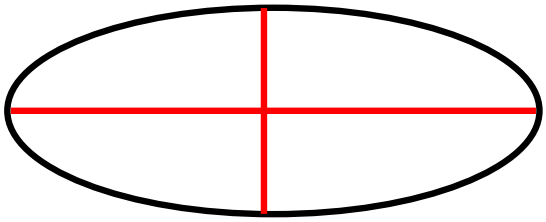

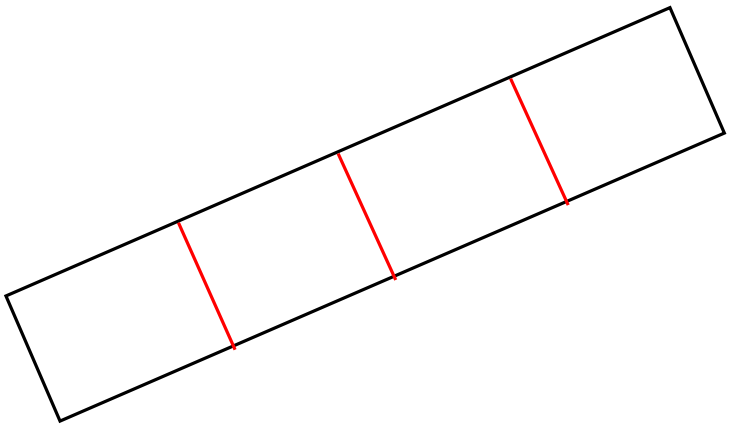

Draw lines to divide these shapes into 4 equal parts.